GCE AS/A level

0974/01

MATHEMATICS – C2
Pure Mathematics

A.M. FRIDAY, 17 May 2013

1½ hours

ADDITIONAL MATERIALS

In addition to this examination paper, you will need:
- a 12 page answer book;
- a Formula Booklet;
- a calculator.

INSTRUCTIONS TO CANDIDATES

Use black ink or black ball-point pen.
Answer **all** questions.
Sufficient working must be shown to demonstrate the **mathematical** method employed.

INFORMATION FOR CANDIDATES

The number of marks is given in brackets at the end of each question or part-question.
You are reminded of the necessity for good English and orderly presentation in your answers.

© WJEC CBAC Ltd.

1. Use the Trapezium Rule with five ordinates to find an approximate value for the integral

$$\int_0^2 \frac{1}{2+x^3}\,dx.$$

Show your working and give your answer correct to three decimal places. [4]

2. *(a)* (i) Show that the equation

$$6\cos\theta + 5\tan\theta = 0$$

may be rewritten in the form

$$6\sin^2\theta - 5\sin\theta - 6 = 0.$$

(ii) Hence find all values of θ in the range $0^\circ \leqslant \theta \leqslant 360^\circ$ satisfying the equation

$$6\cos\theta + 5\tan\theta = 0.$$ [7]

(b) Find all values of x in the range $0^\circ \leqslant x \leqslant 180^\circ$ satisfying

$$\cos(2x - 60^\circ) = 0{\cdot}788.$$ [3]

3.

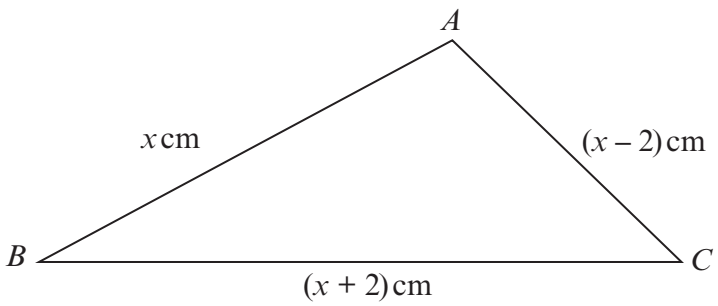

The diagram below shows a sketch of the triangle ABC with $AB = x$ cm, $AC = (x - 2)$ cm and $BC = (x + 2)$ cm.

(a) Show that $\cos B\hat{A}C = \dfrac{x-8}{2x-4}$. [3]

(b) Given that $B\hat{A}C = 120^\circ$,

(i) find the value of x,

(ii) find the size of $A\hat{B}C$. [4]

4. *(a)* An arithmetic series has first term a and common difference d. Prove that the sum of the first n terms of the series is given by

$$S_n = \frac{n}{2}\left[2a + (n-1)d\right].$$ [3]

(b) The sum of the first ten terms of an arithmetic series is 115. The sum of the **next** four terms of this series is 130. Find the first term and the common difference of the arithmetic series. [5]

5. *(a)* Find the sum of the first eighteen terms of the geometric series

$$100 + 80 + 64 + \ldots.$$

Give your answer correct to the nearest whole number. [3]

(b) The second term of a geometric series is -20. The sum to infinity of the series is 64.

(i) Show that r, the common ratio of the series, satisfies the equation

$$16r^2 - 16r - 5 = 0.$$

(ii) Find the value of r, giving a reason for your answer. [6]

6. *(a)* Find $\displaystyle\int\left(\sqrt[4]{x} + \frac{2}{x^5}\right)\mathrm{d}x.$ [2]

(b)

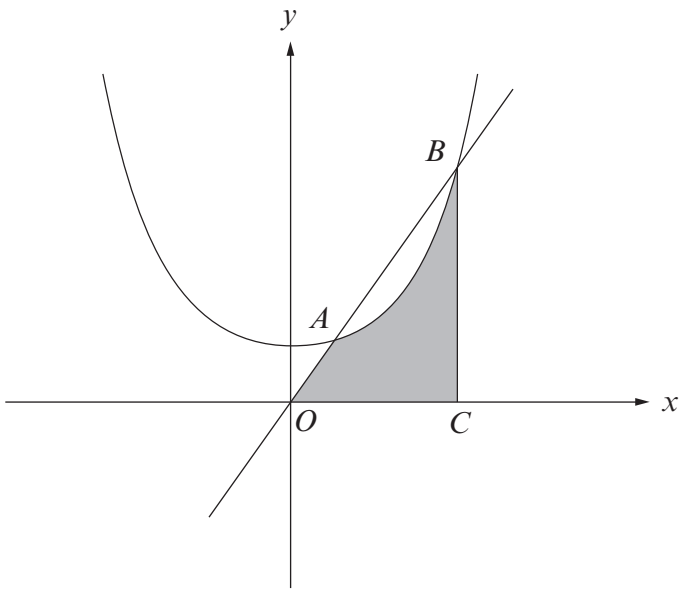

The diagram shows a sketch of the curve $y = x^2 + 3$ and the line $y = 4x$. The curve and the line intersect at the points A and B.
The line BC is parallel to the y-axis.

(i) Showing your working, find the x-coordinates of A and B.

(ii) Find the area of the shaded region. [9]

TURN OVER

© WJEC CBAC Ltd.

7. *(a)* Given that $x > 0$, $y > 0$, show that

$$\log_a xy = \log_a x + \log_a y.$$ [3]

(b) Solve the equation

$$5^{2-3x} = 8.$$

Show your working and give your answer correct to three decimal places. [3]

(c) Solve the equation

$$\log_a 90x^2 - \log_a\left(\frac{5}{x}\right) = \frac{1}{2}\log_a 144x^8.$$ [4]

8. The circle C_1 has centre A and equation

$$x^2 + y^2 + 2x - 6y - 15 = 0.$$

(a) Find the coordinates of A and the radius of C_1. [3]

(b) The line L has equation $y = -x + 9$.

(i) Show that L is not a diameter of C_1.

(ii) Find the coordinates of the points of intersection of L and C_1. [5]

(c) The circle C_2 has centre $B(11, 8)$ and radius 6. Find the shortest distance between the circles C_1 and C_2. [3]

9.

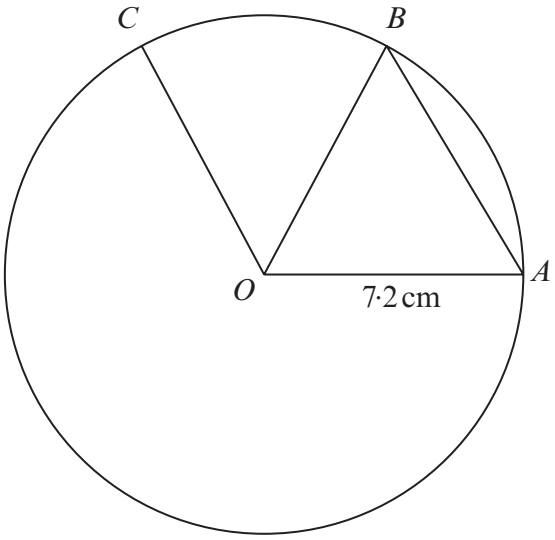

The diagram shows three points A, B and C on a circle with centre O and radius 7·2 cm.

(a) Given that $A\hat{O}B = 1{\cdot}1$ radians, find the area of **triangle** AOB. Give your answer correct to one decimal place. [2]

(b) The area of **sector** BOC is $19{\cdot}44\,\text{cm}^2$. Find the length of the **arc** BC. [3]